Please check the examination details below before entering your candidate information

Candidate surname	Other names

Pearson Edexcel International GCSE

Centre Number | Candidate Number

Monday 7 January 2019

Morning (Time: 2 hours) | Paper Reference **4MA1/1HR**

Mathematics A

Level 1/2
Paper 1HR
Higher Tier

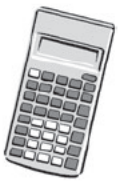

You must have:
Ruler graduated in centimetres and millimetres, protractor, compasses, pen, HB pencil, eraser, calculator. Tracing paper may be used.

Total Marks

Instructions

- Use **black** ink or ball-point pen.
- **Fill in the boxes** at the top of this page with your name, centre number and candidate number.
- Answer **all** questions.
- Without sufficient working, correct answers may be awarded no marks.
- Answer the questions in the spaces provided – *there may be more space than you need.*
- **Calculators may be used.**
- You must **NOT** write anything on the formulae page. Anything you write on the formulae page will gain NO credit.

Information

- The total mark for this paper is 100.
- The marks for **each** question are shown in brackets – *use this as a guide as to how much time to spend on each question.*

Advice

- Read each question carefully before you start to answer it.
- Check your answers if you have time at the end.

Turn over ▶

©2019 Pearson Education Ltd.
1/1/1/1/

P 5 9 0 2 2 A 0 1 2 8

Pearson

International GCSE Mathematics

Formulae sheet – Higher Tier

Arithmetic series

Sum to n terms, $S_n = \frac{n}{2}[2a + (n-1)d]$

The quadratic equation

The solutions of $ax^2 + bx + c = 0$ where $a \neq 0$ are given by:

$$x = \frac{-b \pm \sqrt{b^2 - 4ac}}{2a}$$

Area of trapezium $= \frac{1}{2}(a+b)h$

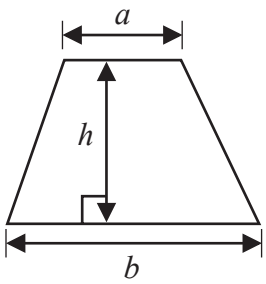

Trigonometry

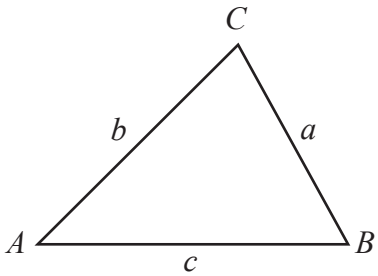

In any triangle *ABC*

Sine Rule $\frac{a}{\sin A} = \frac{b}{\sin B} = \frac{c}{\sin C}$

Cosine Rule $a^2 = b^2 + c^2 - 2bc\cos A$

Area of triangle $= \frac{1}{2}ab\sin C$

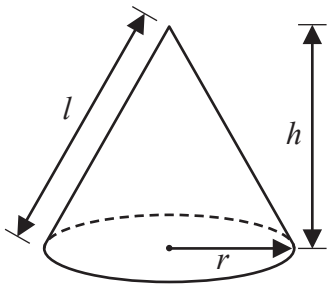

Volume of cone $= \frac{1}{3}\pi r^2 h$

Curved surface area of cone $= \pi r l$

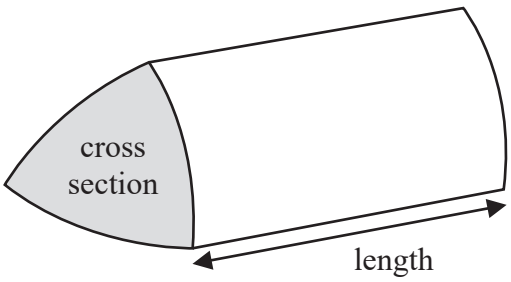

Volume of prism
= area of cross section × length

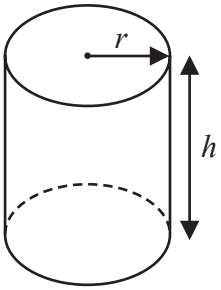

Volume of cylinder $= \pi r^2 h$
Curved surface area of cylinder $= 2\pi r h$

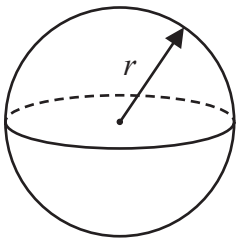

Volume of sphere $= \frac{4}{3}\pi r^3$

Surface area of sphere $= 4\pi r^2$

P 5 9 0 2 2 A 0 2 2 8

DO NOT WRITE IN THIS AREA
DO NOT WRITE IN THIS AREA
DO NOT WRITE IN THIS AREA

DO NOT WRITE IN THIS AREA
DO NOT WRITE IN THIS AREA
DO NOT WRITE IN THIS AREA

Answer ALL TWENTY THREE questions.

Write your answers in the spaces provided.

You must write down all the stages in your working.

1 Show that $1\frac{2}{3} + 2\frac{3}{4} = 4\frac{5}{12}$

(Total for Question 1 is 3 marks)

2 There are 60 children in a club.

In the club, the ratio of the number of girls to the number of boys is 3 : 1

$\frac{3}{5}$ of the girls play a musical instrument.

$\frac{4}{5}$ of the boys play a musical instrument.

What fraction of the 60 children play a musical instrument?

(Total for Question 2 is 4 marks)

DO NOT WRITE IN THIS AREA
DO NOT WRITE IN THIS AREA
DO NOT WRITE IN THIS AREA

3

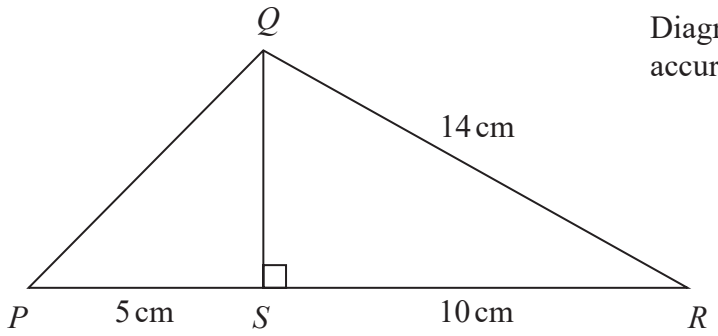

Diagram **NOT** accurately drawn

In triangle *PQR*,

S is the point on *PR* such that angle *RSQ* = 90°
RQ = 14 cm
RS = 10 cm
SP = 5 cm

Work out the length of *PQ*.

cm

(Total for Question 3 is 4 marks)

DO NOT WRITE IN THIS AREA
DO NOT WRITE IN THIS AREA
DO NOT WRITE IN THIS AREA

4 a, a, b and 40 are four numbers.

a is the least number.
40 is the greatest number.

The range of the four numbers is 14
The median of the four numbers is 30

Work out the value of a and the value of b.

$a =$

$b =$

(Total for Question 4 is 3 marks)

DO NOT WRITE IN THIS AREA
DO NOT WRITE IN THIS AREA
DO NOT WRITE IN THIS AREA

DO NOT WRITE IN THIS AREA
DO NOT WRITE IN THIS AREA
DO NOT WRITE IN THIS AREA

5 The Shanghai Maglev Train takes 8 minutes to travel a distance of 30.5 kilometres.

Work out the average speed of the train.
Give your answer in kilometres per hour.

kilometres per hour

(Total for Question 5 is 3 marks)

6

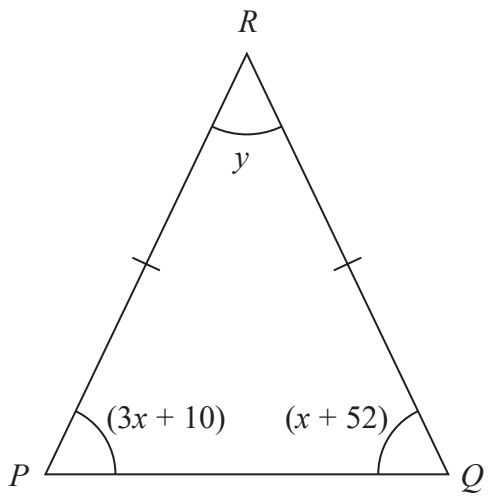

Diagram **NOT** accurately drawn

The diagram shows the triangle PQR.

In the diagram, all the angles are in degrees.

$RP = RQ$

Find the value of y.
Show clear algebraic working.

$y =$

(Total for Question 6 is 4 marks)

DO NOT WRITE IN THIS AREA
DO NOT WRITE IN THIS AREA
DO NOT WRITE IN THIS AREA

7

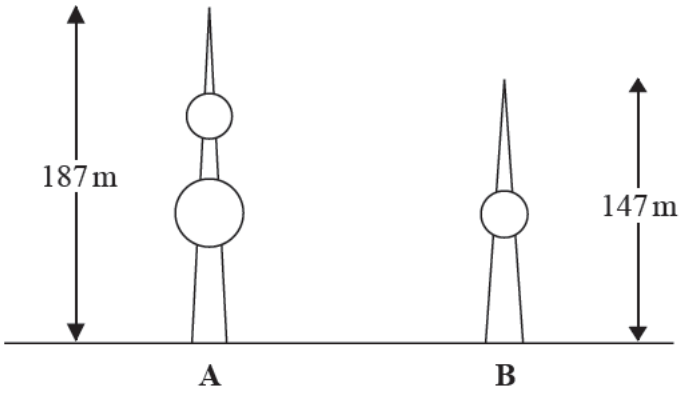

Diagram **NOT** accurately drawn

The diagram shows two water towers in Kuwait.

The real height of tower **A** is 187 m.
The real height of tower **B** is 147 m.

Ahmed makes a scale model of both towers.

The height of tower **A** on the scale model is 90 cm.

Work out the height of tower **B** on the scale model.
Give your answer correct to the nearest centimetre.

cm

(Total for Question 7 is 3 marks)

DO NOT WRITE IN THIS AREA
DO NOT WRITE IN THIS AREA
DO NOT WRITE IN THIS AREA

8 Solve the simultaneous equations

$$4x + 2y = 9$$

$$x - 4y = 9$$

Show clear algebraic working.

$x =$

$y =$

(Total for Question 8 is 3 marks)

DO NOT WRITE IN THIS AREA
DO NOT WRITE IN THIS AREA
DO NOT WRITE IN THIS AREA

9 $N = 480 \times 10^9$

(a) Write N as a number in standard form.

(1)

(b) Write N as a product of powers of its prime factors.
Show your working clearly.

(3)

(c) Find the largest factor of N that is an odd number.

(1)

(Total for Question 9 is 5 marks)

DO NOT WRITE IN THIS AREA
DO NOT WRITE IN THIS AREA
DO NOT WRITE IN THIS AREA

10

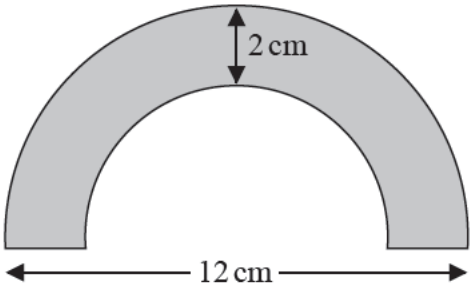

Diagram **NOT** accurately drawn

The shape, shown shaded in the diagram, is the region between two semicircles.

The diameter of the outer semicircle is 12 cm.
The shape has constant thickness 2 cm.

Calculate the area of the shape.
Give your answer as a multiple of π.

cm^2

(Total for Question 10 is 3 marks)

DO NOT WRITE IN THIS AREA
DO NOT WRITE IN THIS AREA
DO NOT WRITE IN THIS AREA

DO NOT WRITE IN THIS AREA
DO NOT WRITE IN THIS AREA
DO NOT WRITE IN THIS AREA

11 There are 12 boys and 8 girls in a class.
The boys and the girls have some coins.

The mean number of coins that the boys have is 5.5
The girls have a total of 18 coins.

Work out the mean number of coins the 20 children have.

(Total for Question 11 is 3 marks)

12 Here are the first four terms of a sequence of fractions.

$$\frac{1}{1} \quad \frac{2}{3} \quad \frac{3}{5} \quad \frac{4}{7}$$

The numerators of the fractions form the sequence of whole numbers 1 2 3 4 …
The denominators of the fractions form the sequence of odd numbers 1 3 5 7 …

(a) Write down an expression, in terms of n, for the nth term of this sequence of fractions.

(2)

(b) Using algebra, prove that when the square of any odd number is divided by 4 the remainder is 1

(3)

(Total for Question 12 is 5 marks)

DO NOT WRITE IN THIS AREA
DO NOT WRITE IN THIS AREA
DO NOT WRITE IN THIS AREA

13 A curve **C** has equation $y = x^3 - x^2 - 8x + 12$

(a) Find $\frac{dy}{dx}$

$\frac{dy}{dx} =$

(2)

The curve **C** has two turning points.

(b) Work out the x coordinates of the two turning points.
Show your working clearly.

(3)

(c) Show that the x-axis is a tangent to the curve **C**.

(2)

(Total for Question 13 is 7 marks)

DO NOT WRITE IN THIS AREA
DO NOT WRITE IN THIS AREA
DO NOT WRITE IN THIS AREA

14

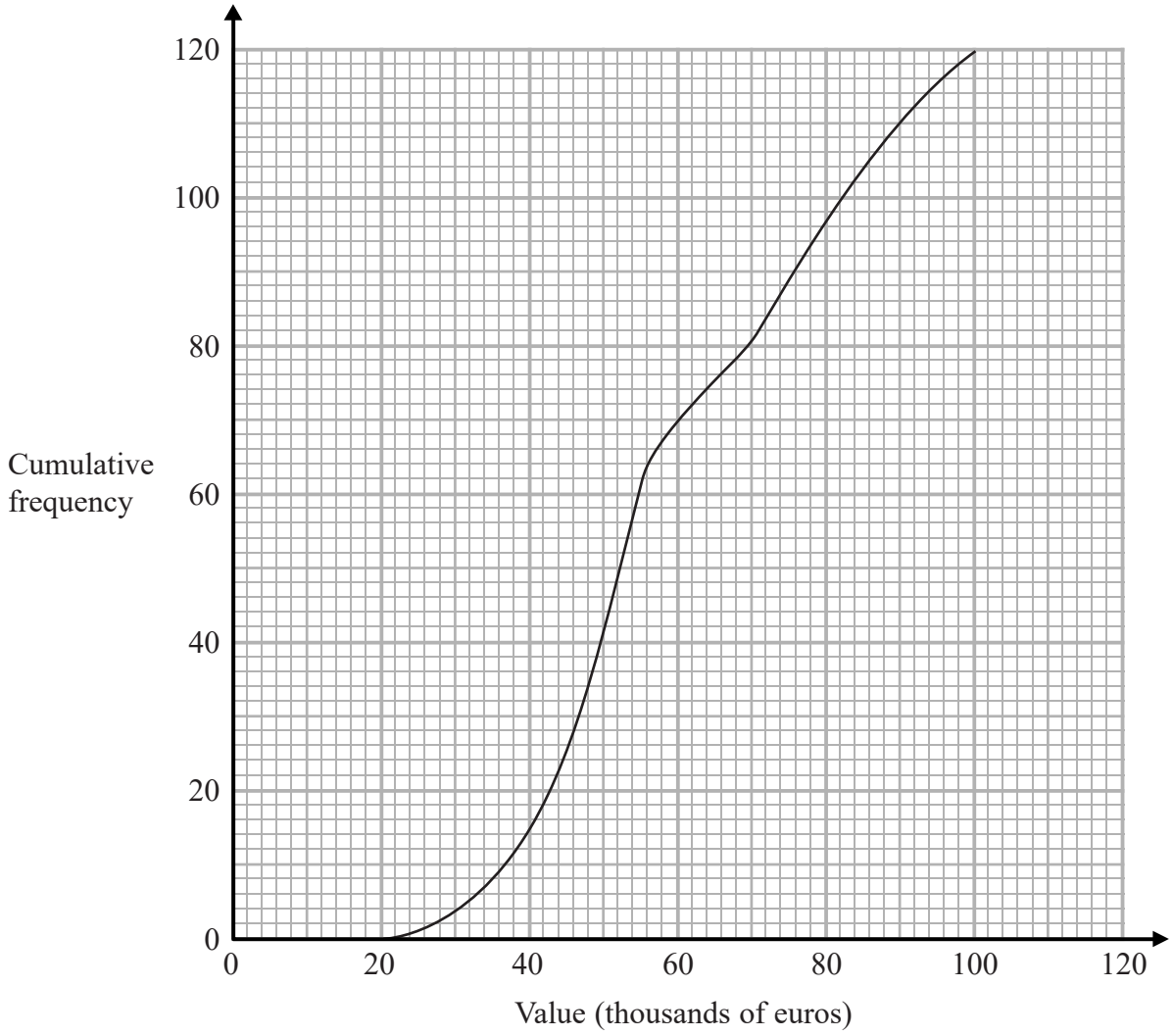

The cumulative frequency diagram gives information about the values, in thousands of euros, of 120 apartments in 2015

(a) Find an estimate for the number of these apartments with a value of 80 thousand euros or less in 2015

(1)

DO NOT WRITE IN THIS AREA
DO NOT WRITE IN THIS AREA
DO NOT WRITE IN THIS AREA

The table gives information about the values, in thousands of euros, of the same 120 apartments in 2018

Value in thousands of euros (v)	**Cumulative frequency**
$0 < v \leqslant 20$	0
$0 < v \leqslant 40$	15
$0 < v \leqslant 60$	44
$0 < v \leqslant 80$	85
$0 < v \leqslant 100$	102
$0 < v \leqslant 120$	120

(b) On the grid opposite, draw a cumulative frequency diagram for this information.

(2)

(c) Find an estimate for the increase in the median value for these apartments from 2015 to 2018

thousand euros

(2)

(Total for Question 14 is 5 marks)

DO NOT WRITE IN THIS AREA
DO NOT WRITE IN THIS AREA
DO NOT WRITE IN THIS AREA

15 (a) Simplify $(3x^2y^5)^4$

(2)

(b) Expand and simplify $4n(n - 3)(n + 5)$

(2)

(c) Factorise $4c^2 - 9d^2$

(1)

(d) Simplify fully $\dfrac{x^2 - 7x + 12}{4x - x^2}$

(3)

(Total for Question 15 is 8 marks)

DO NOT WRITE IN THIS AREA
DO NOT WRITE IN THIS AREA
DO NOT WRITE IN THIS AREA

16 There are 12 beads in a bag.

7 of the beads are red.
3 of the beads are green.
2 of the beads are yellow.

Lucy takes at random a bead from the bag and keeps it.
Then Julian takes at random a bead from the bag.

(a) Work out the probability that they each take a yellow bead.

(2)

(b) Work out the probability that the beads they take are **not** the same colour.

(3)

(Total for Question 16 is 5 marks)

DO NOT WRITE IN THIS AREA
DO NOT WRITE IN THIS AREA
DO NOT WRITE IN THIS AREA

17

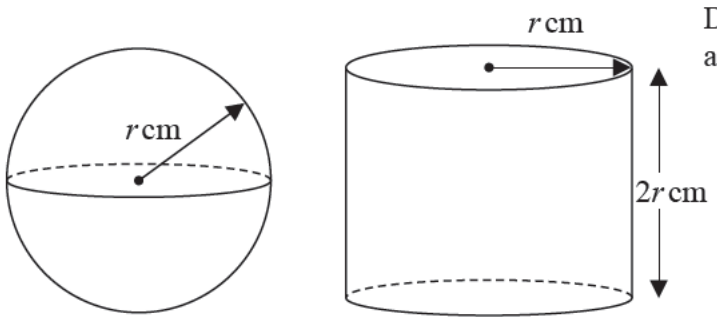

Diagram **NOT** accurately drawn

Here are a solid sphere and a solid cylinder.

The radius of the sphere is r cm.
The radius of the cylinder is r cm.
The height of the cylinder is $2r$ cm.

The total surface area of the cylinder is $k\pi$ cm^2

(a) Find an expression for k in terms of r.

(2)

DO NOT WRITE IN THIS AREA
DO NOT WRITE IN THIS AREA
DO NOT WRITE IN THIS AREA

(b) Show that the ratio

total surface area of the cylinder : total surface area of the sphere

is the same as the ratio

volume of the cylinder : volume of the sphere

(3)

(Total for Question 17 is 5 marks)

18 Show that $\dfrac{\sqrt{8}}{\sqrt{8}-2}$ can be written in the form $n + \sqrt{n}$, where n is an integer.

Show your working clearly.

(Total for Question 18 is 3 marks)

DO NOT WRITE IN THIS AREA
DO NOT WRITE IN THIS AREA
DO NOT WRITE IN THIS AREA

19

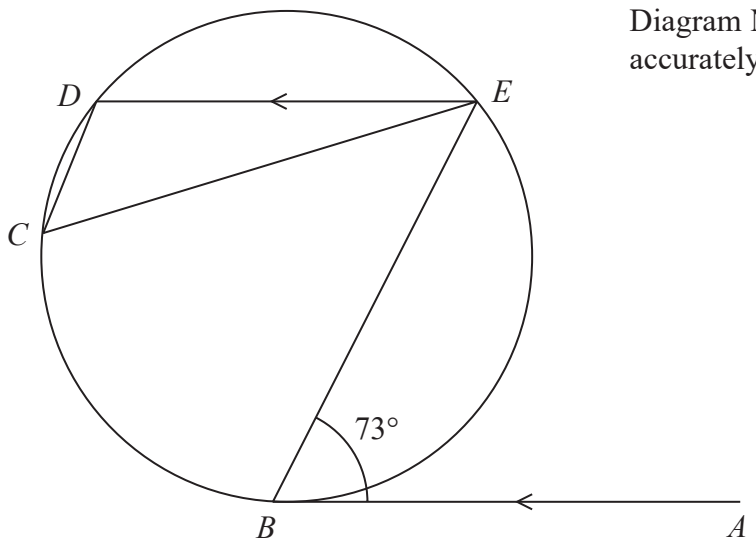

Diagram **NOT** accurately drawn

B, *C*, *D* and *E* are points on a circle.

AB is the tangent at *B* to the circle.
AB is parallel to *ED*.
Angle *ABE* = 73°

Work out the size of angle *DCE*.
Give a reason for each stage of your working.

°

(Total for Question 19 is 5 marks)

DO NOT WRITE IN THIS AREA
DO NOT WRITE IN THIS AREA
DO NOT WRITE IN THIS AREA

20

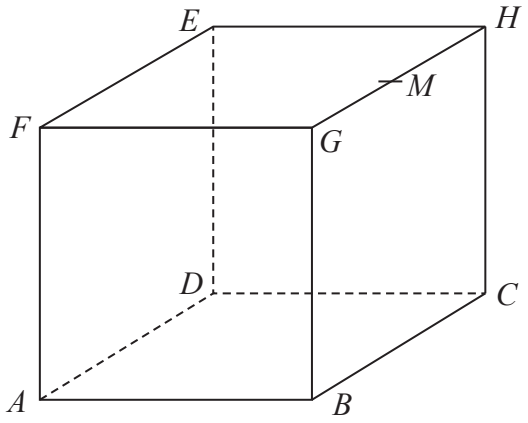

Diagram **NOT** accurately drawn

Here is a cube *ABCDEFGH*.

M is the midpoint of the edge *GH*.

Find the size of the angle between the line *MA* and the plane *ABCD*.
Give your answer correct to 1 decimal place.

°

(Total for Question 20 is 4 marks)

DO NOT WRITE IN THIS AREA
DO NOT WRITE IN THIS AREA
DO NOT WRITE IN THIS AREA

21

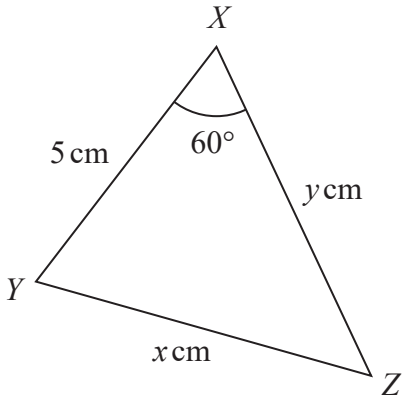

Diagram **NOT** accurately drawn

Here is a triangle *XYZ*.

The perimeter of the triangle is k cm.

Given that $x = y - 1$
find the value of k.
Show your working clearly.

$k =$

(Total for Question 21 is 5 marks)

DO NOT WRITE IN THIS AREA
DO NOT WRITE IN THIS AREA
DO NOT WRITE IN THIS AREA

22

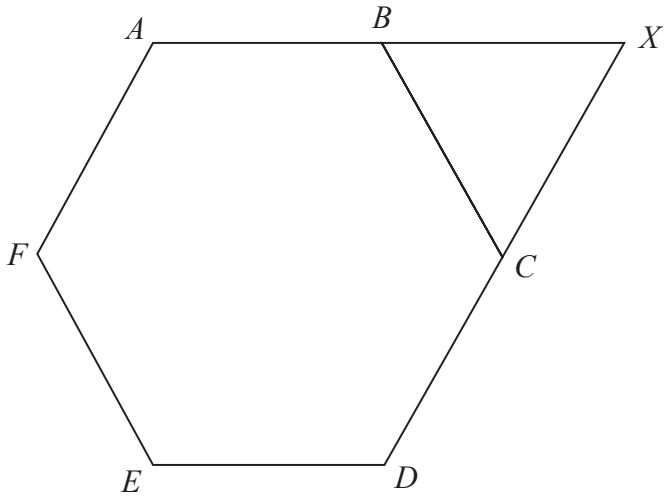

Diagram **NOT** accurately drawn

ABCDEF is a regular hexagon.

ABX and *DCX* are straight lines.

$\overrightarrow{AB} = \mathbf{a}$ $\overrightarrow{BC} = \mathbf{b}$

Find $\overrightarrow{EX}$ in terms of **a** and **b**.
Give your answer in its simplest form.

(Total for Question 22 is 4 marks)

DO NOT WRITE IN THIS AREA
DO NOT WRITE IN THIS AREA
DO NOT WRITE IN THIS AREA

23 The function f is defined as $f(x) = \dfrac{\sqrt{x^2 + k^2}}{x}$ for $x > 0$ and where k is a positive number.

(a) Find the value of p for which $f^{-1}(p) = k$

$p =$

(3)

The function g is defined as $g(x) = x^2$ for $x > 0$

(b) Given that $gf(a) = k$ for $k > 1$
find an expression for a in terms of k.

$a =$

(3)

(Total for Question 23 is 6 marks)

TOTAL FOR PAPER IS 100 MARKS

DO NOT WRITE IN THIS AREA
DO NOT WRITE IN THIS AREA
DO NOT WRITE IN THIS AREA

DO NOT WRITE IN THIS AREA
DO NOT WRITE IN THIS AREA
DO NOT WRITE IN THIS AREA

BLANK PAGE

BLANK PAGE

DO NOT WRITE IN THIS AREA
DO NOT WRITE IN THIS AREA
DO NOT WRITE IN THIS AREA